Spring Lines of Symmetry

Complete the other halves of these spring pictures.

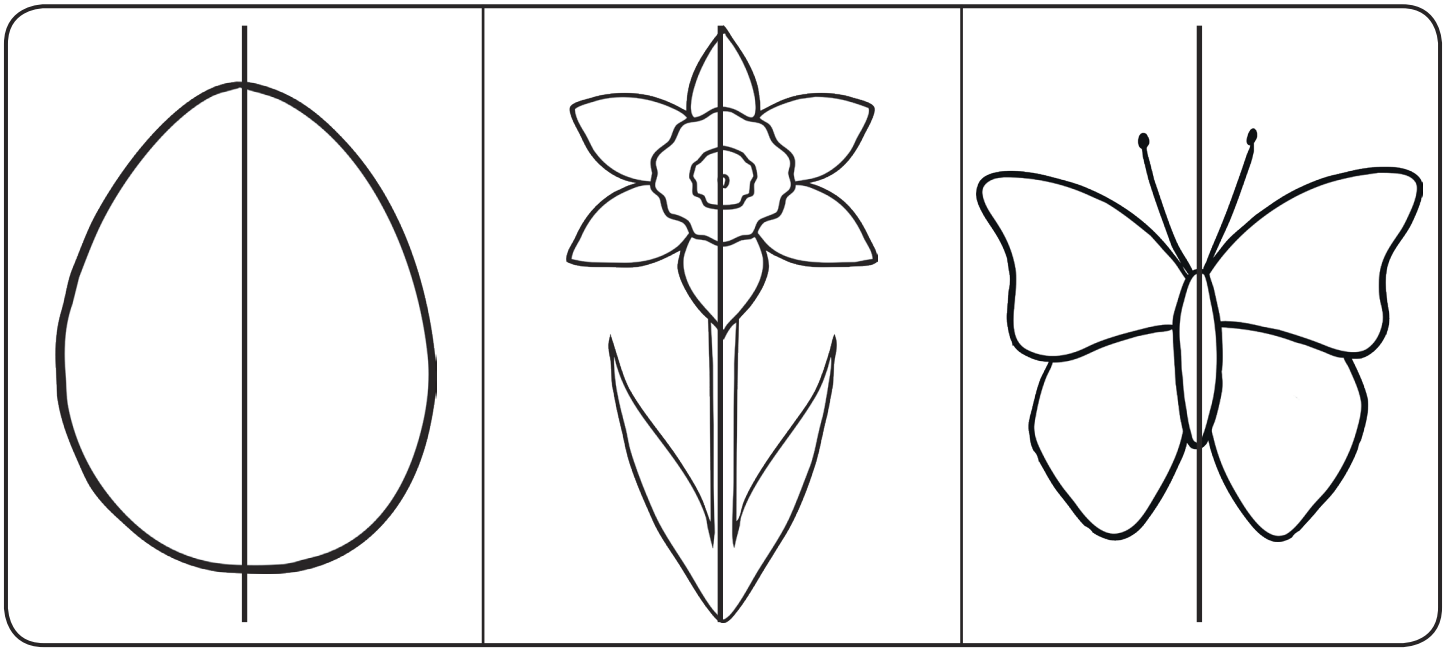

Are these lines of symmetry correct? Tick or cross.

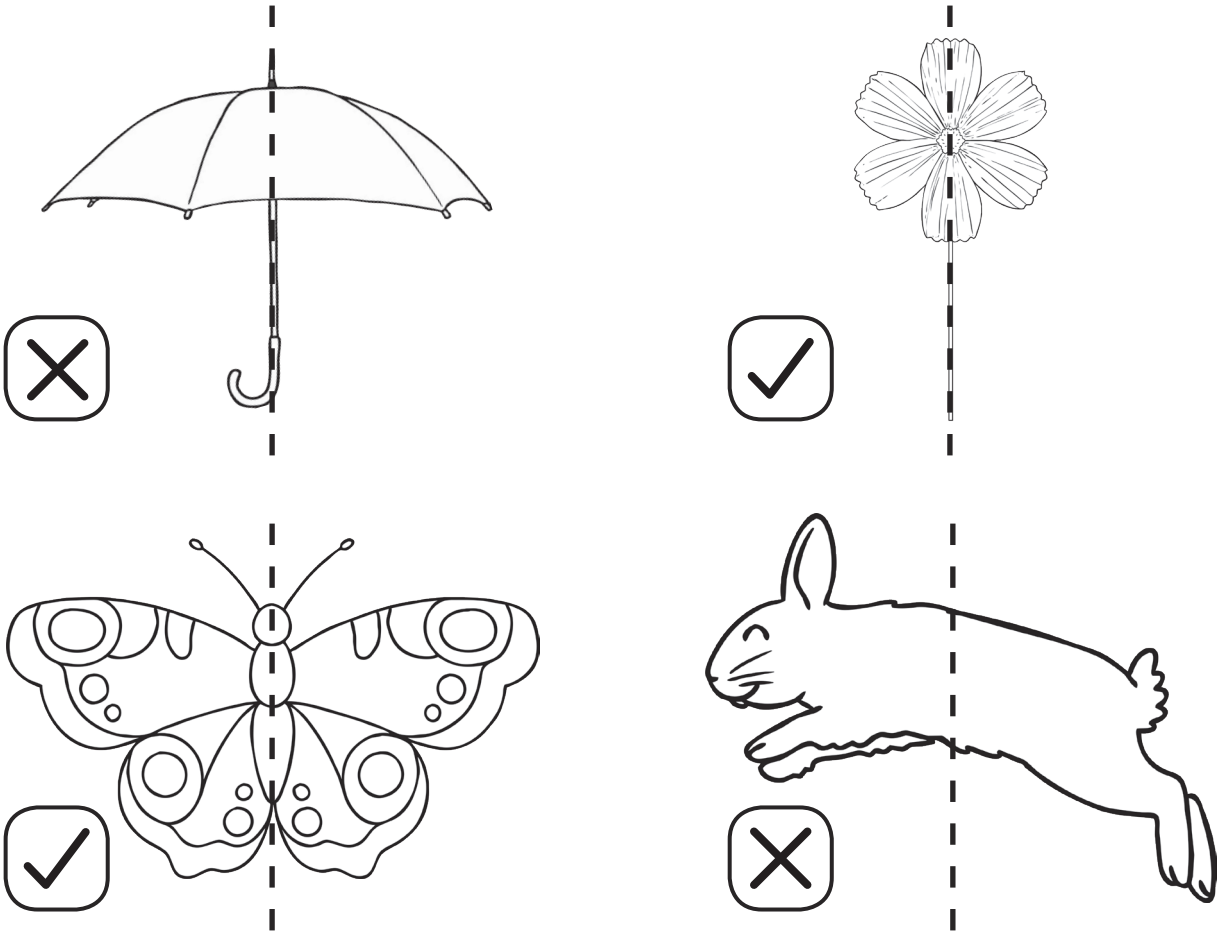

Spring Lines of Symmetry

Complete the other halves of these spring pictures.

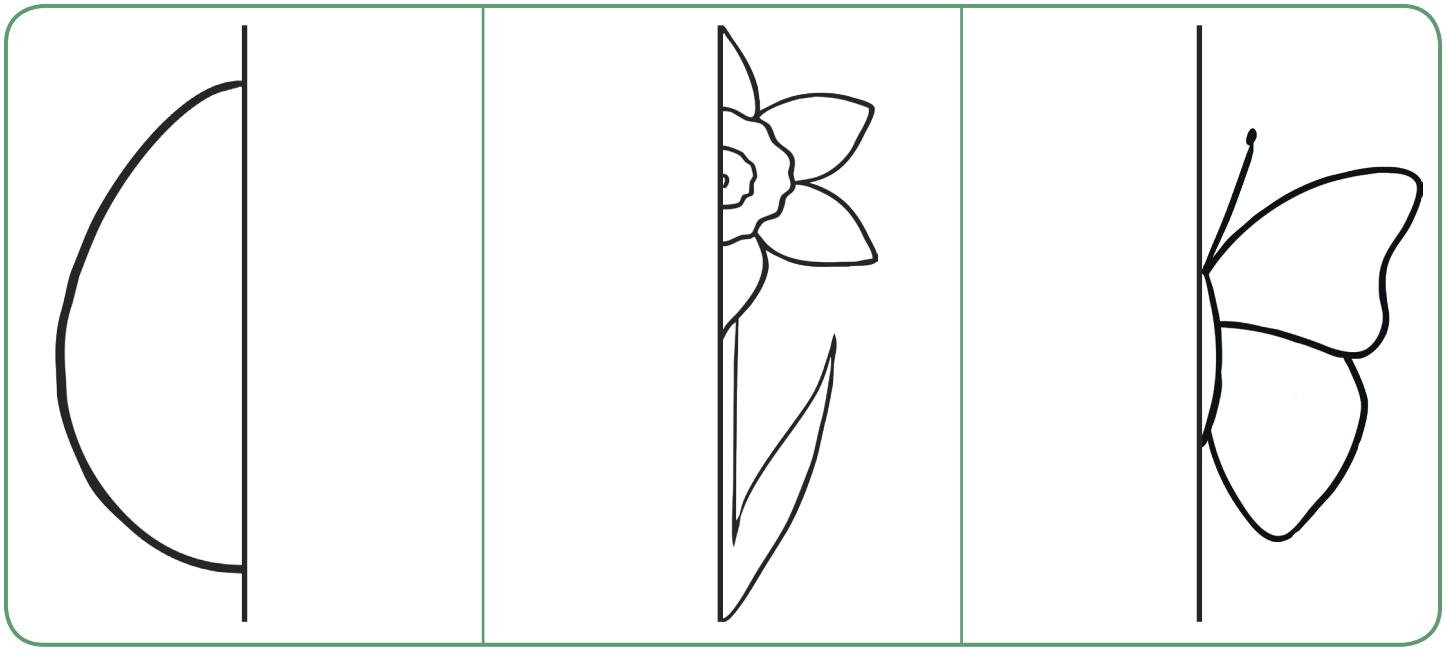

Are these lines of symmetry correct? Tick or cross.

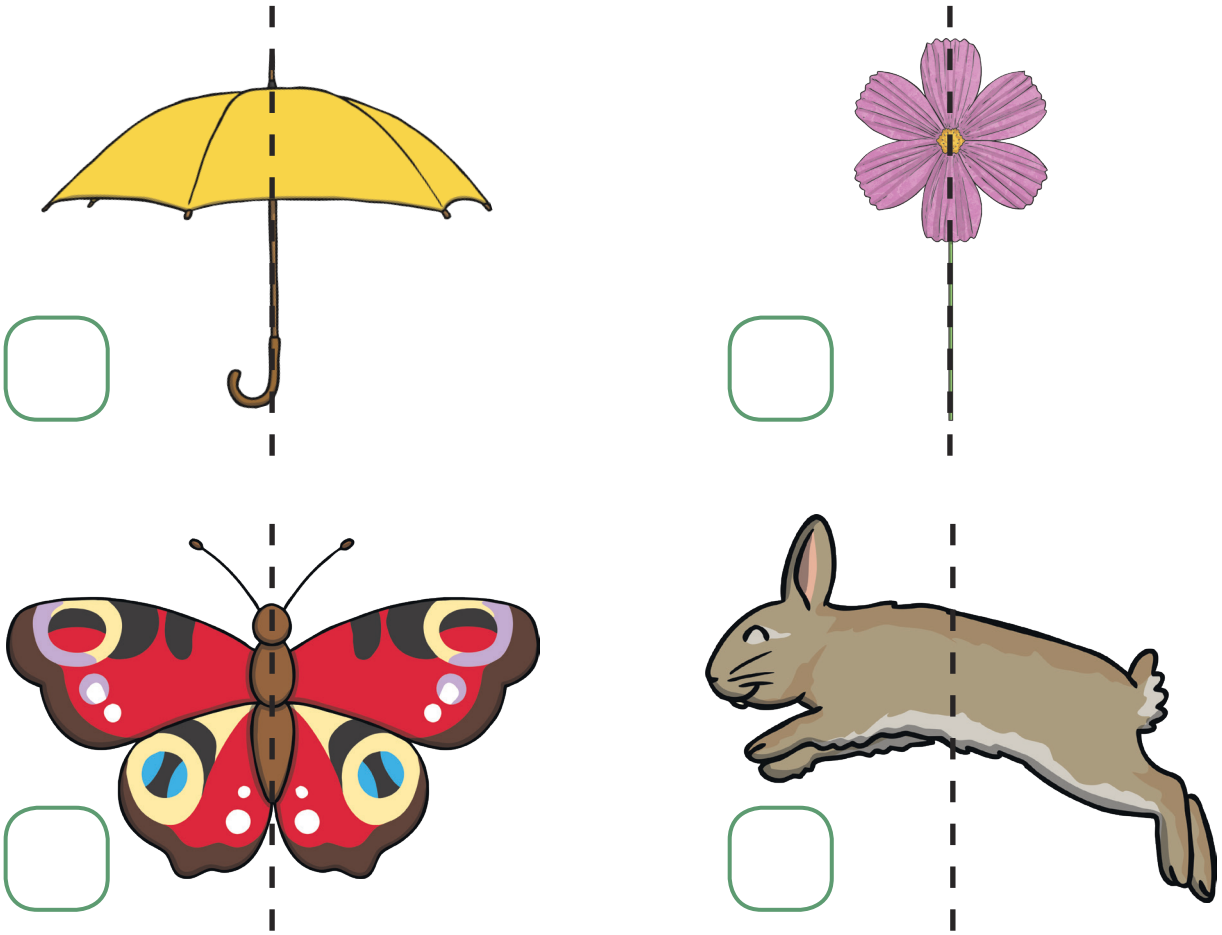